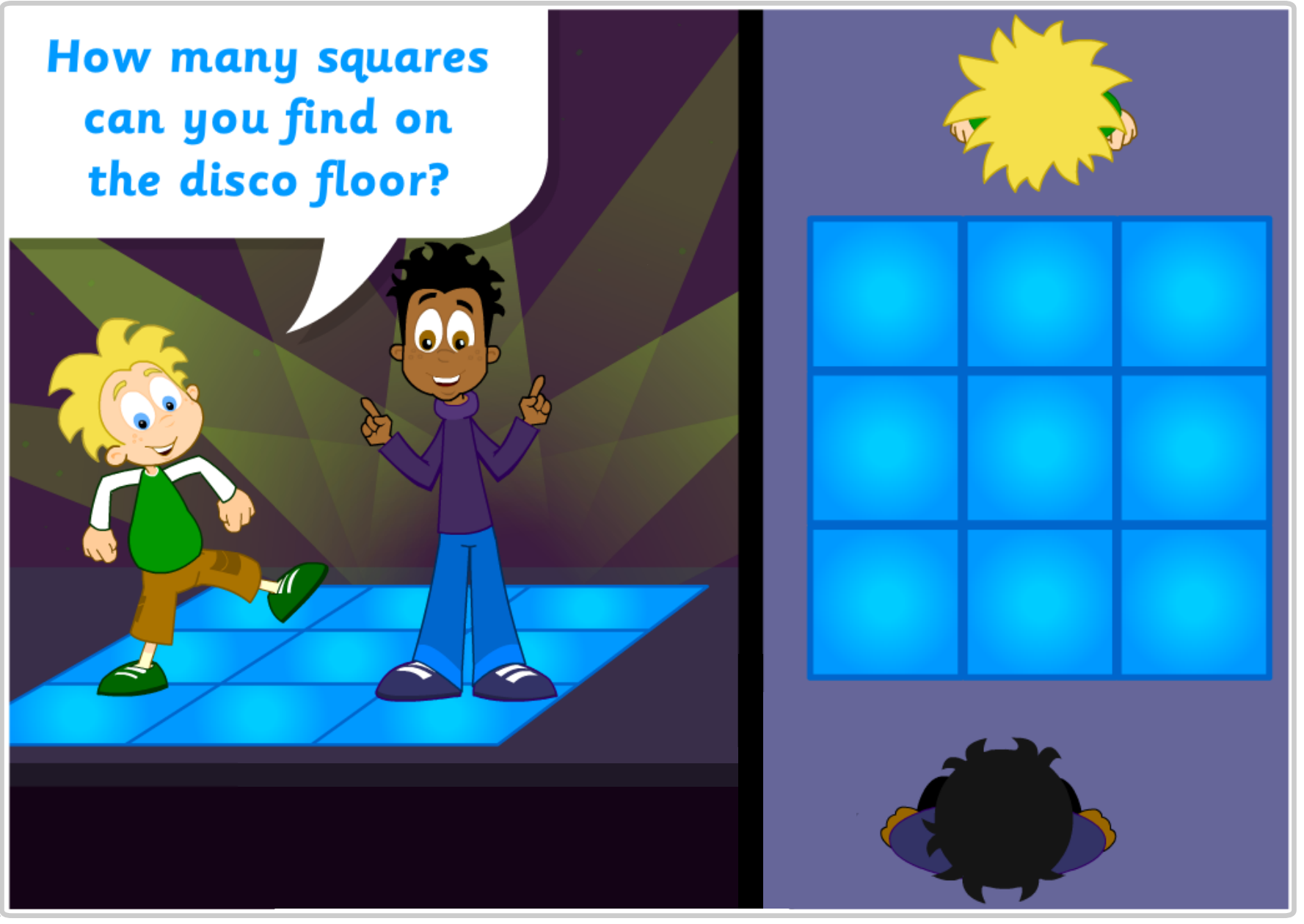

© EducationCity.com
This may be reproduced for class use within current subscriber institutions.

You can find 14 squares on the disco floor! Did you find them all?

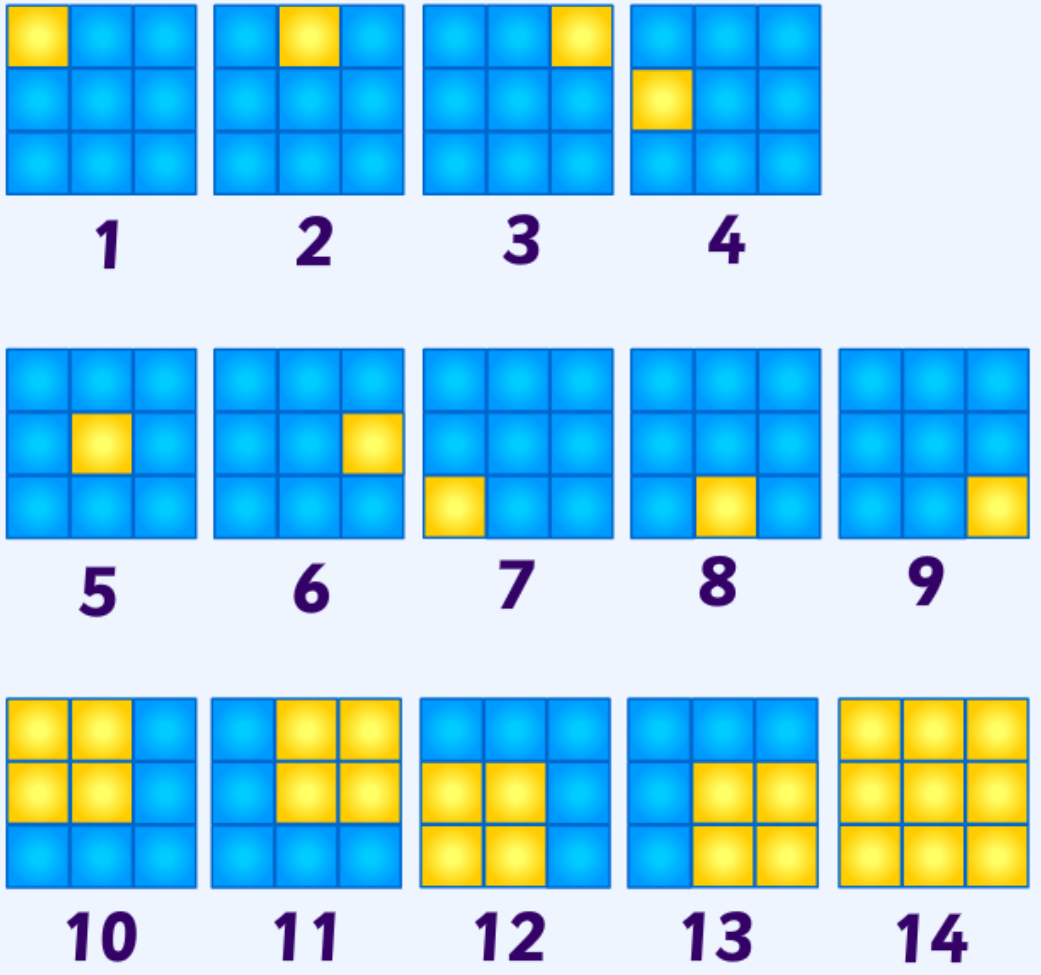

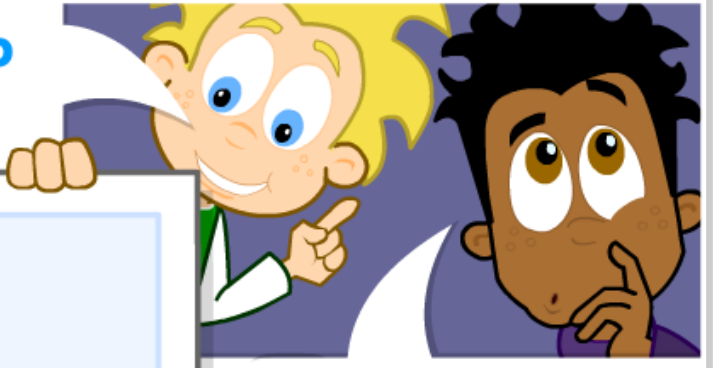

If the floor looked like this, how many squares could you find?

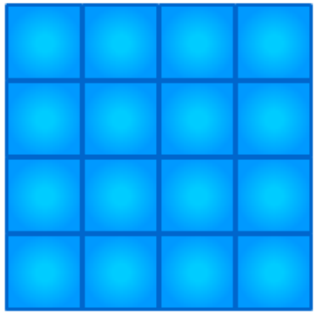

© EducationCity.com
This may be reproduced for class use within current subscriber institutions.